1. Write the total.

200 + 40 + 7 =

2. Match each addition to a multiplication.

One is done for you.

	3×4
$4 + 4 + 4 + 4 + 4$	6×5
$3 + 3 + 3$	3×3
$6 + 6 + 6 + 6 + 6$	6×4
$6 + 6 + 6$	4×5
	6×3

3.

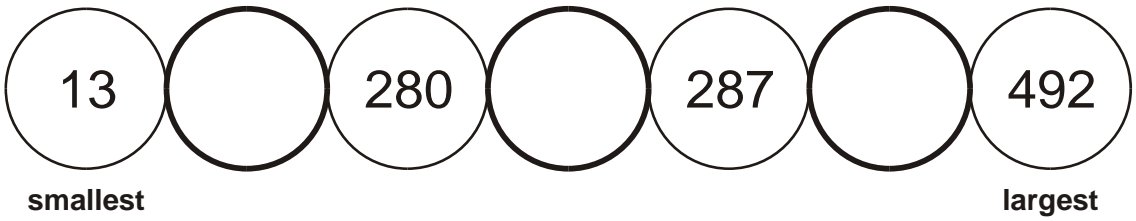

Write these numbers in the circles.

All the numbers must be in order.

310 93 281

4. Write numbers in the boxes to make this correct.

350 + ☐ + ☐ = 420

5.

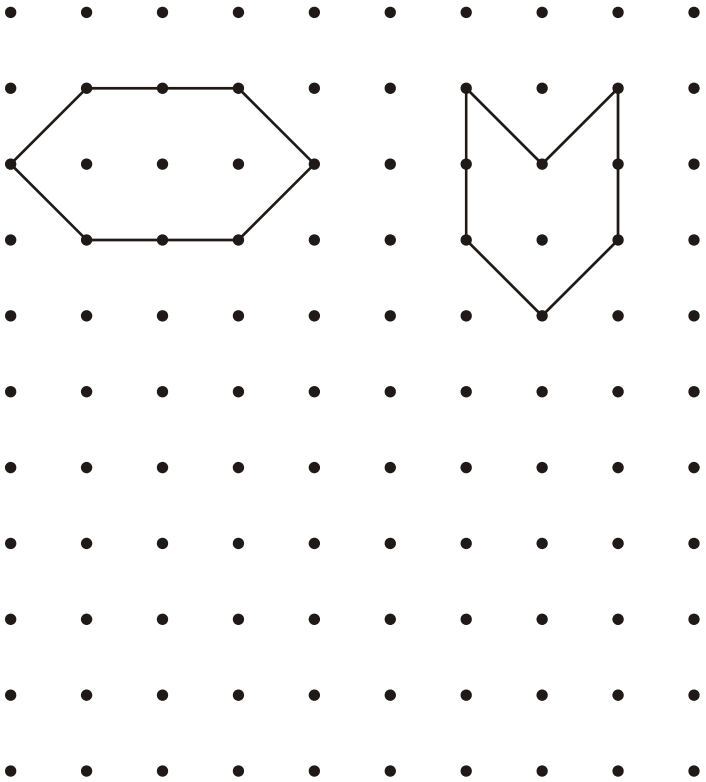

Use the dots to draw a **different** hexagon.

You may use a ruler.

6. Write the missing number.

994 $\xrightarrow{\textbf{10}\text{ more}}$ $\boxed{}$

7.

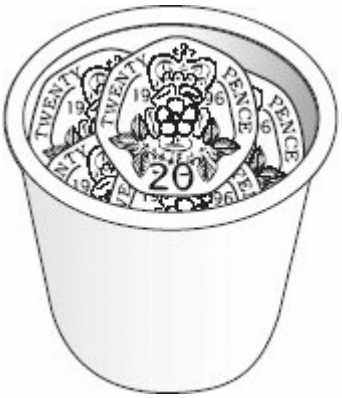

Harry saves **20p** coins.

He has saved **£3.20**

How many **coins** has he saved?

Show how you work it out in the box.

coins

8.

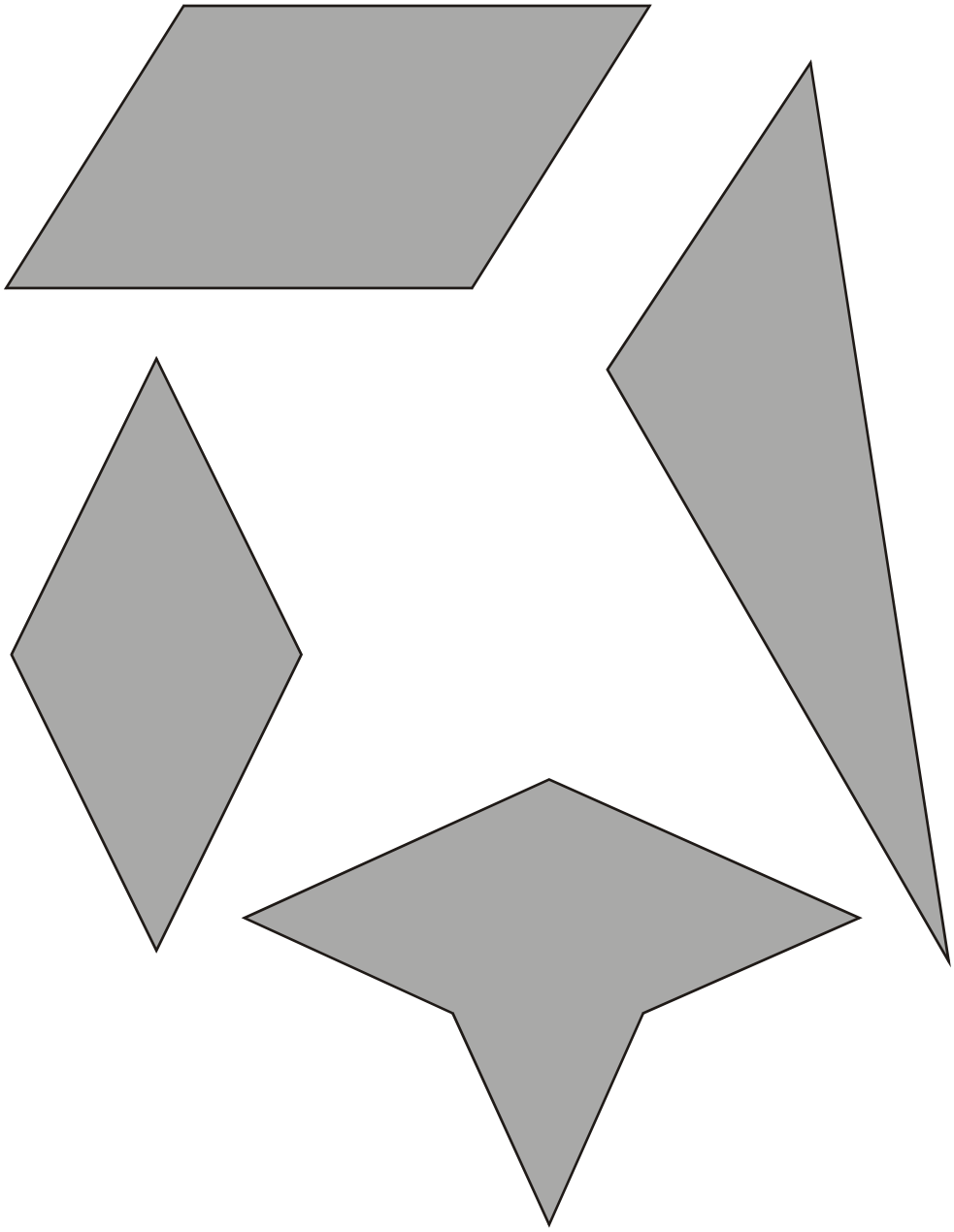

Two of these shapes have **no** lines of symmetry.

Draw a cross (**x**) on them.

You may use a mirror.

9.

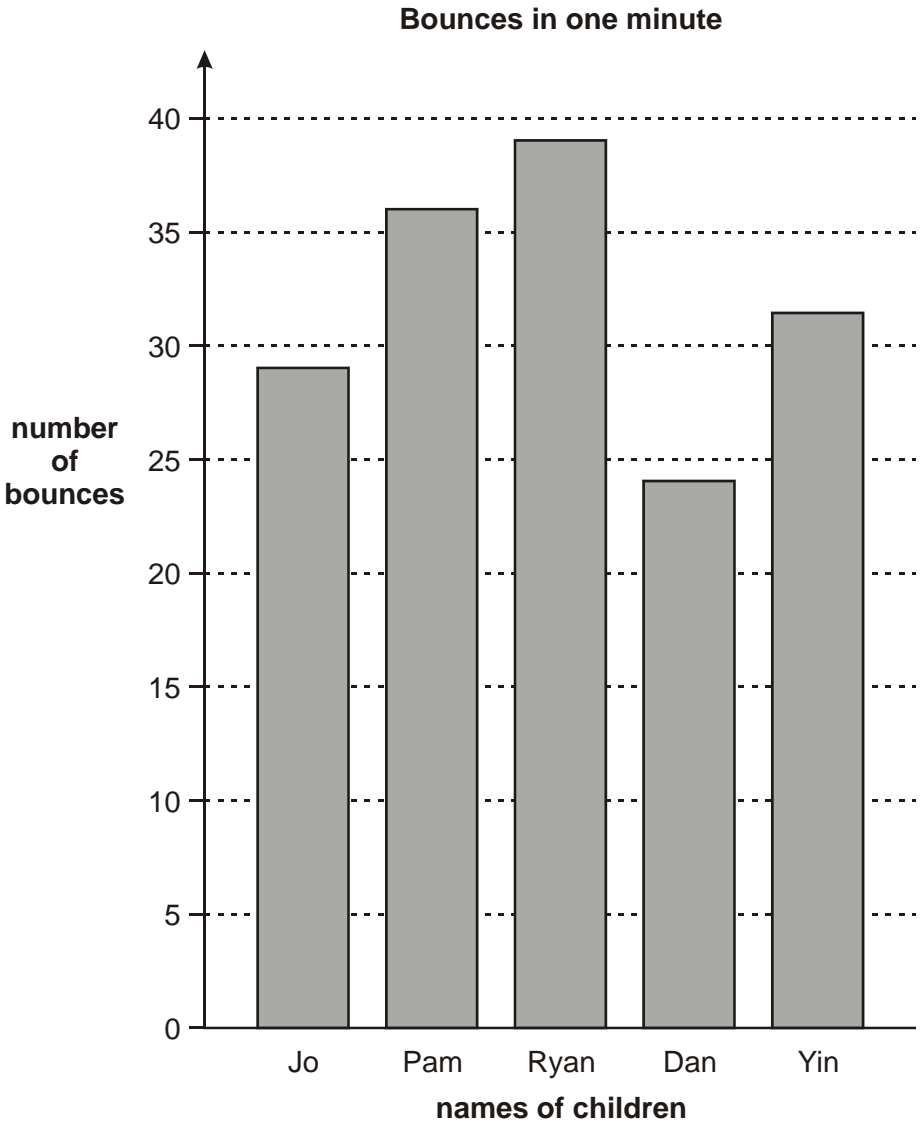

Look at this graph.

(a) Who bounced the ball **between 25 and 35 times**?

[ ] and [ ]

(b) How many times did Pam bounce the ball?

[ ] times

10. Write the answer.

82 – 45 =

11. Write the total.

156 + 83 =

12.

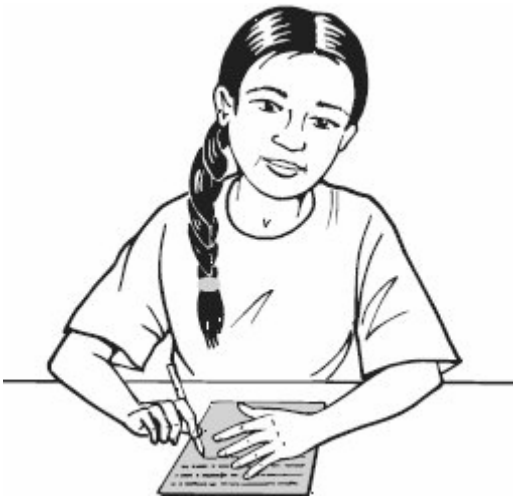

Sita worked out the correct answer to **16 × 5**

Her answer was **80**

Show how she could have worked out her answer.

80

13.

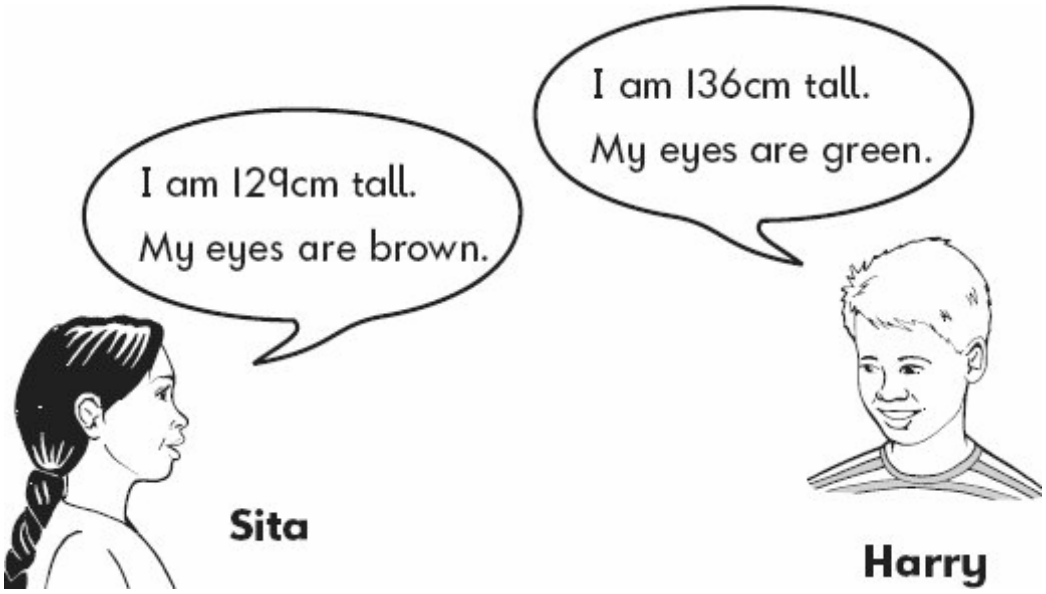

Write Sita's and Harry's names in the correct boxes on the diagram.

	is taller than 130cm	is **not** taller than 130cm
has brown eyes		
does **not** have brown eyes		

14.

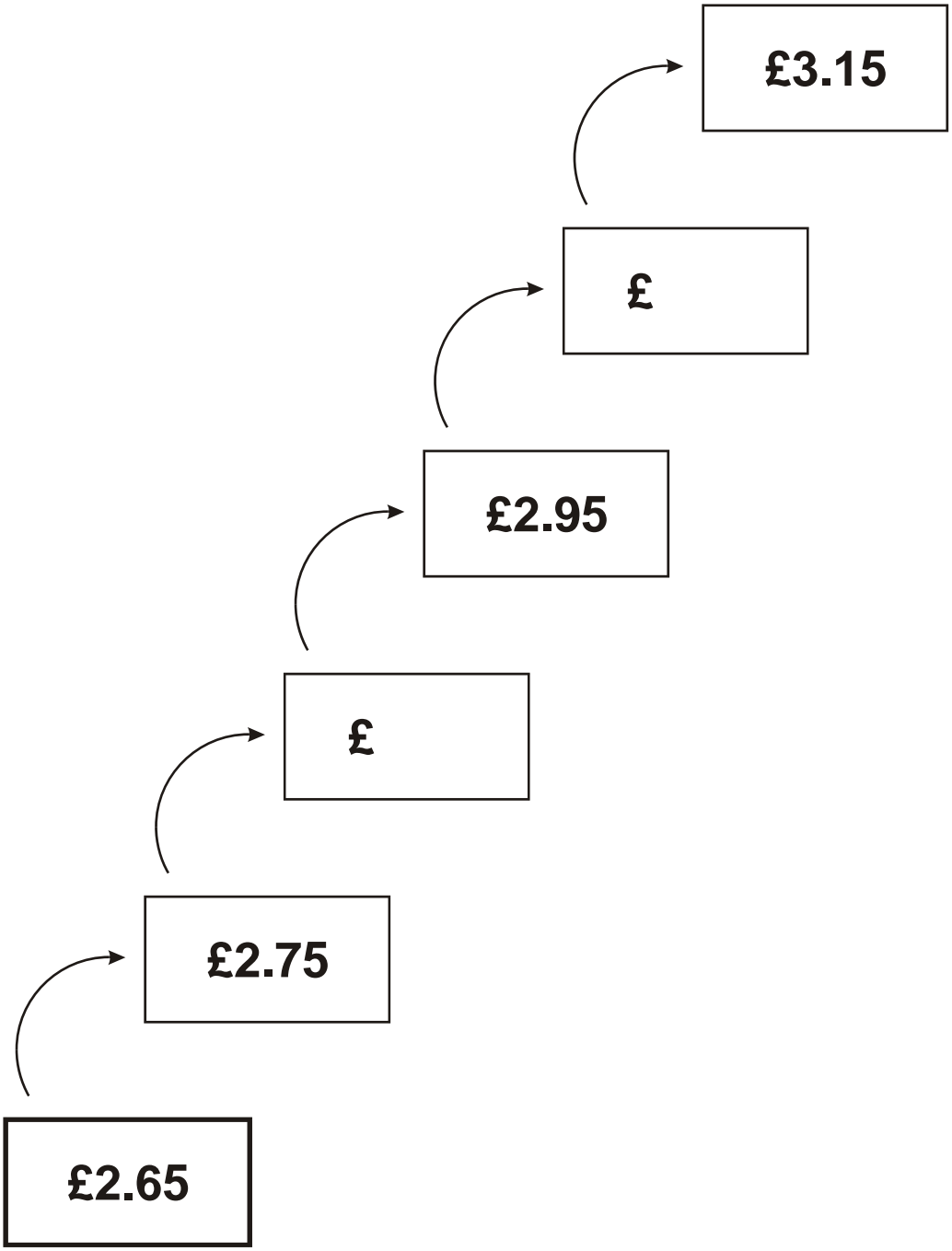

Write the missing amounts in this sequence.

The same amount is added each time.

15.

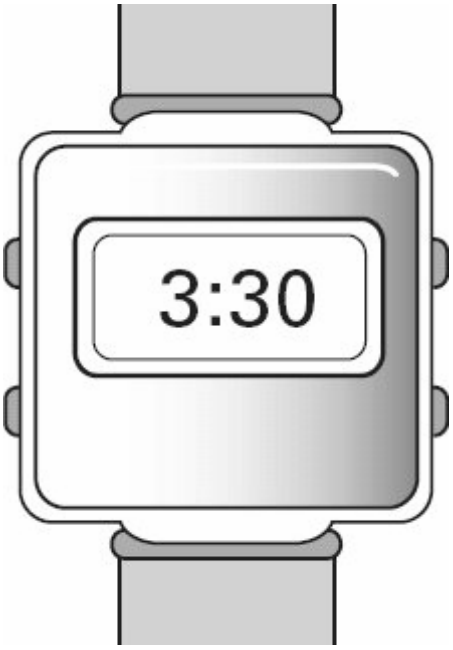

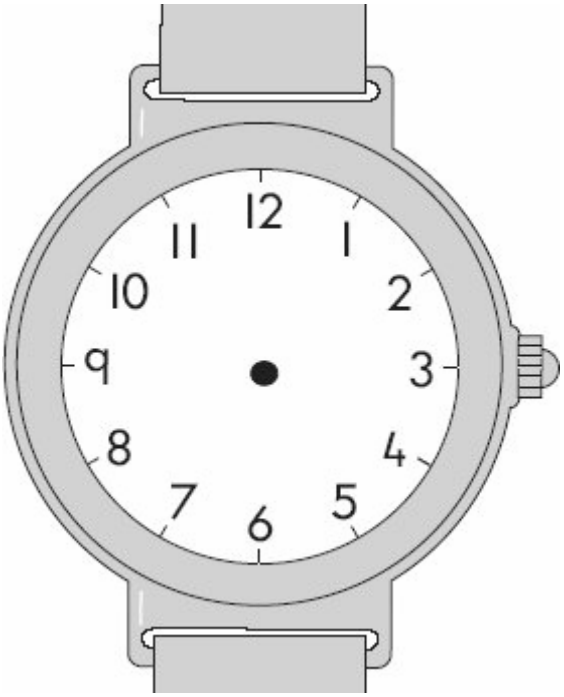

Sita's watch shows this time.

Harry's watch shows the same time.

Draw the hands on his watch.

16. Look at these cards.

3	5	8	6

(a) Use each card **once** to make the **largest** total.

[ ][ ] + [ ][ ]

(b) What is the total?

[ ]

17.

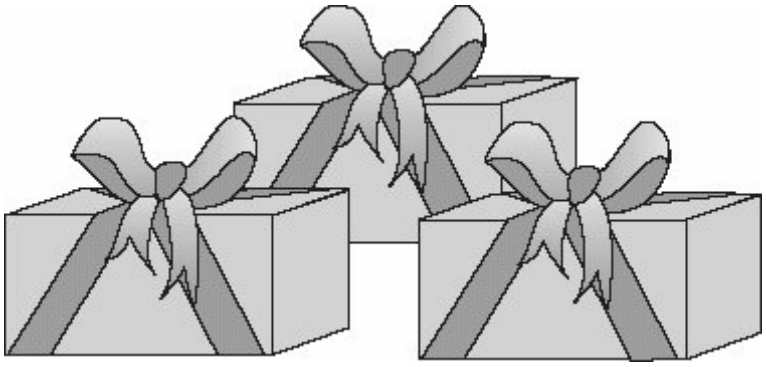

Sita has **3m 60cm** of ribbon.

She cuts it into **3** equal pieces.

How long is each piece?

[ ] m [ ] cm

18. Write the missing number to make this correct.

$$\frac{1}{4} \text{ of } 24 \quad = \quad \frac{1}{2} \text{ of } \boxed{}$$

19.

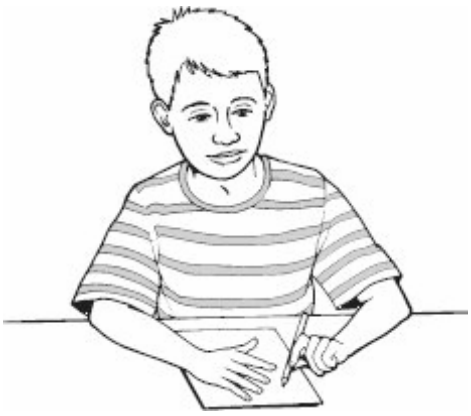

Harry does English and maths homework each week.

It takes him a total of two and a half hours.

He spends **80** minutes doing English homework.

How many **minutes** does he spend doing maths homework?

minutes

20.

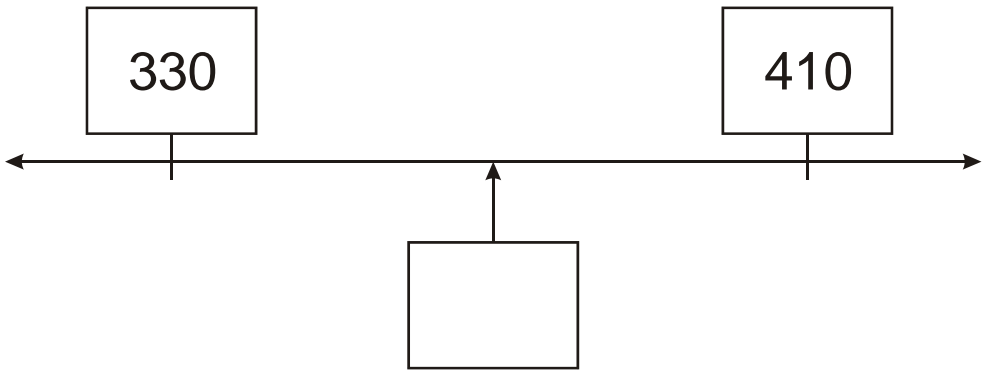

Which number comes **halfway** between **330** and **410** ?

Write it in the box.

21. Write the answer.

1000 – 143 =