MEASURES

LEVEL 2C (easiest)

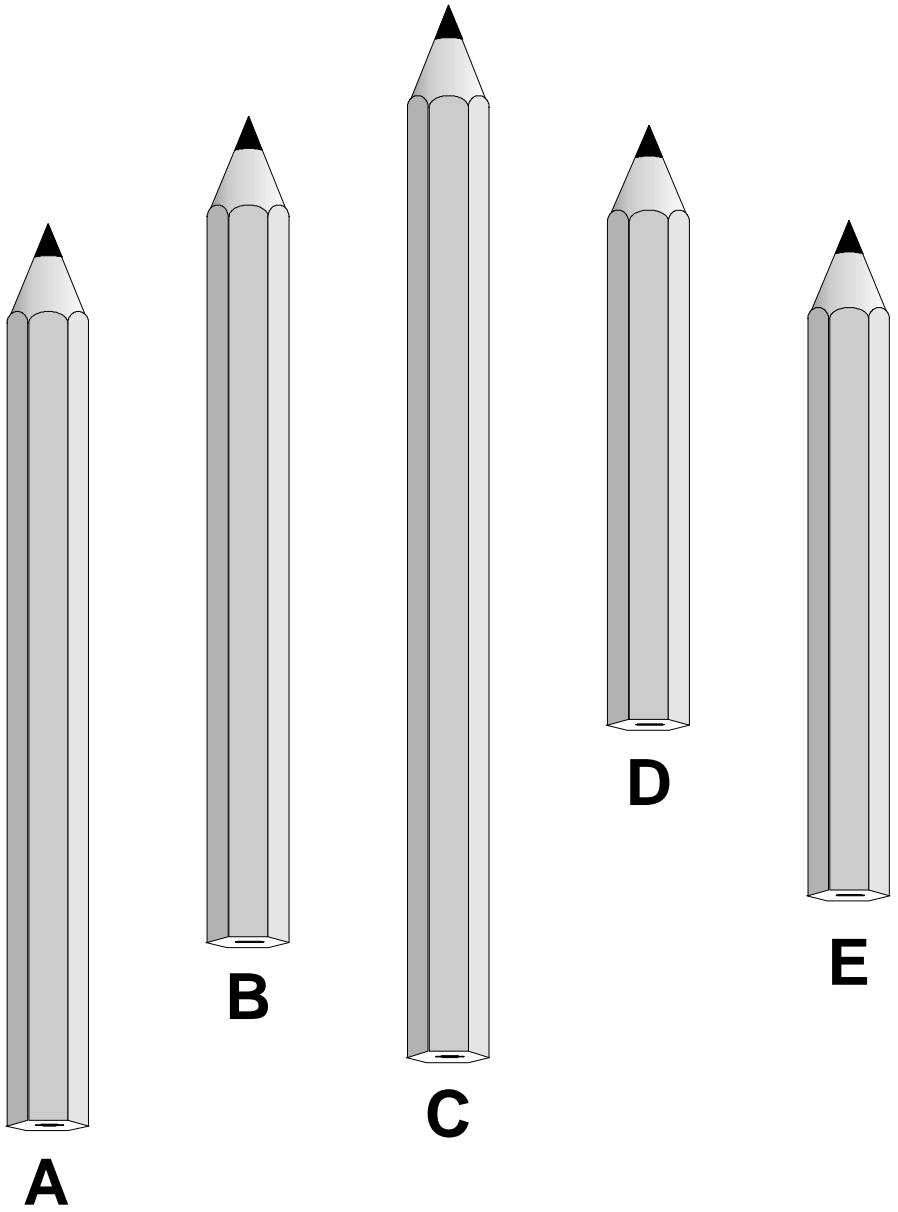

1. Pencil **C** is the longest pencil.

Order the rest of the pencils. You may use a ruler.

longest shortest

C				**D**

2.

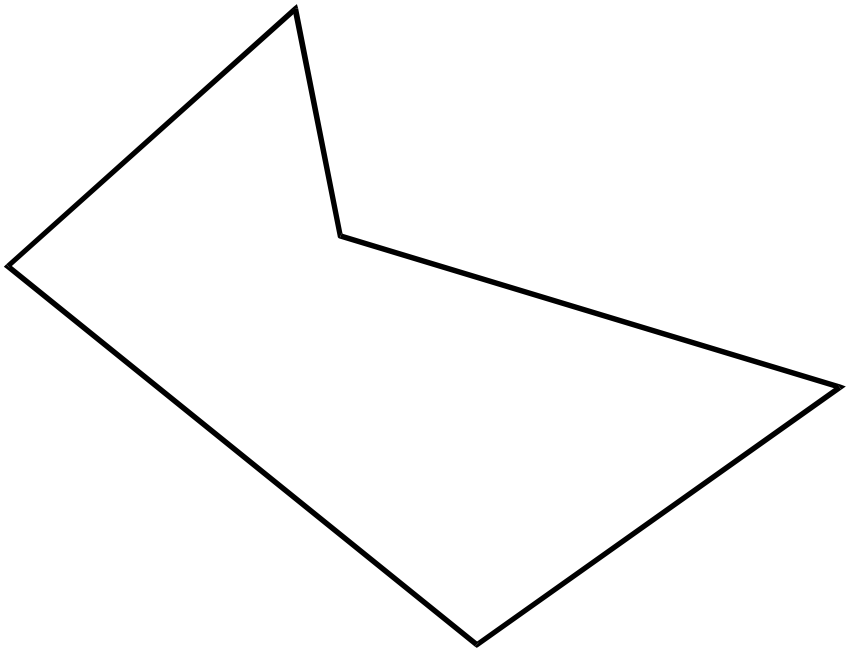

Tick (✓) the side of the shape which is **7cm** (centimetres) long.

Use a ruler.

3.

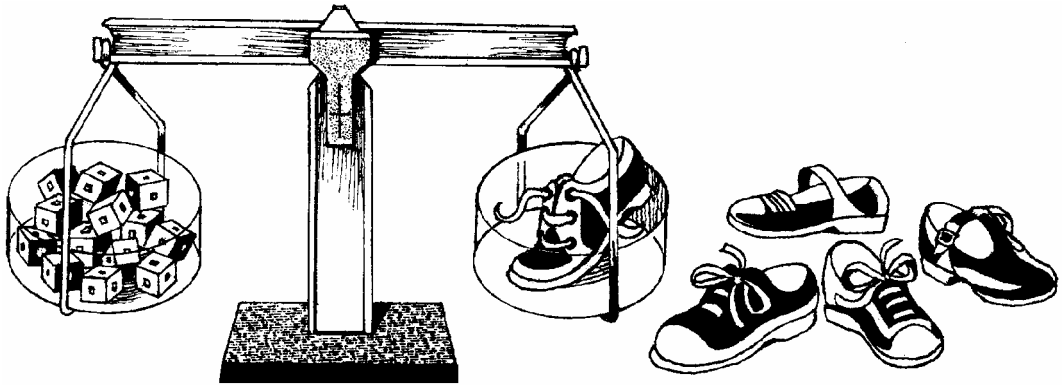

5 children used cubes to balance one of their shoes.

This table shows the number of cubes they needed.

	cubes
Roma	16
Tina	13
Gareth	18
Ali	20
Susan	15

(a) Whose shoe is heaviest?

(b) Whose shoe is two cubes lighter than Gareth's shoe?

LEVEL 2B

4.

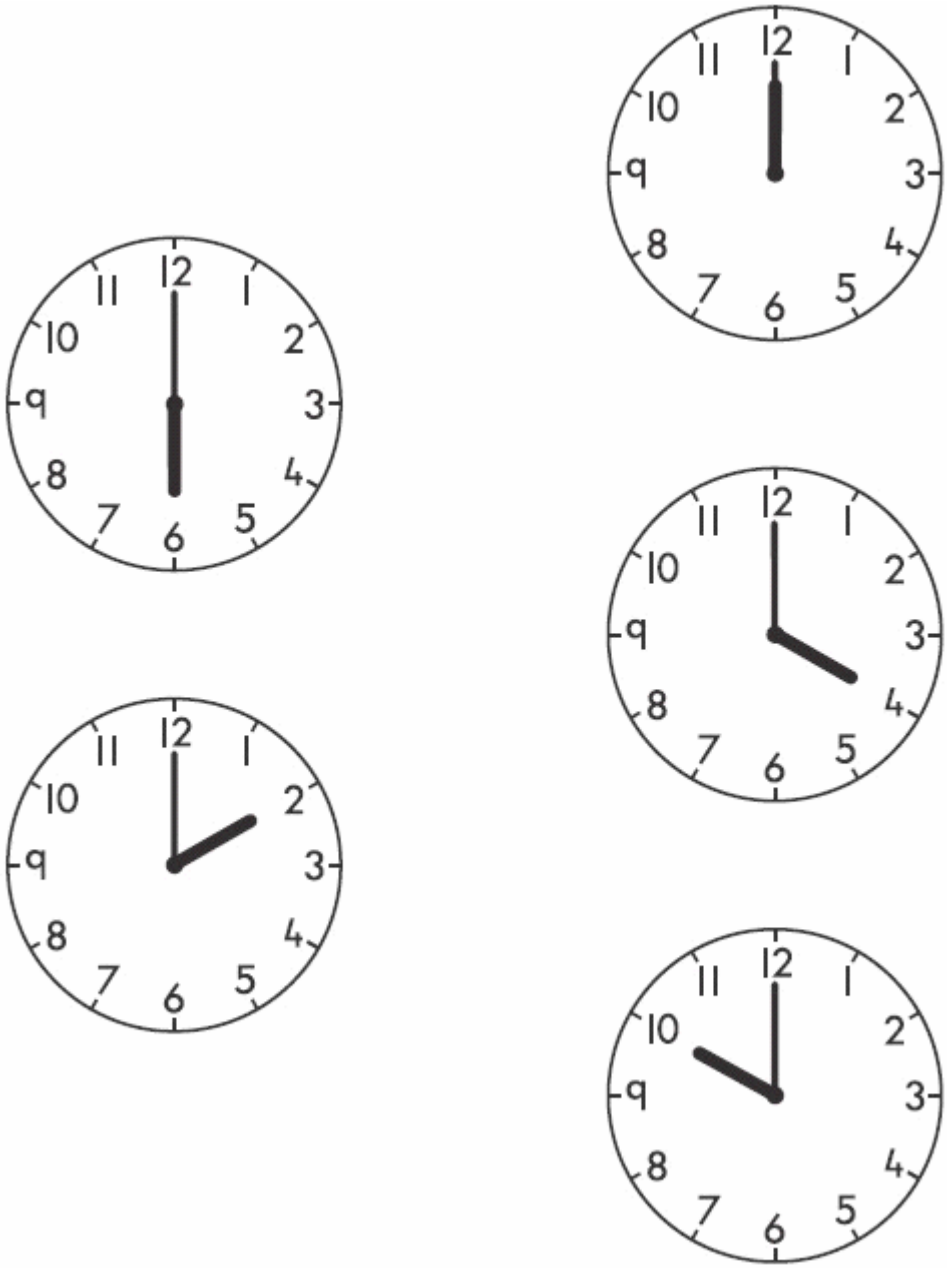

One clock shows a time between **3 o'clock** and **5 o'clock** in the same afternoon.

Tick (✓) it.

5.

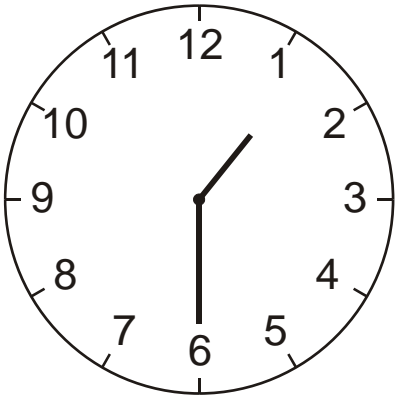

Look at this clock.

What time will the clock show **two hours later**?

Tick (✓) it.

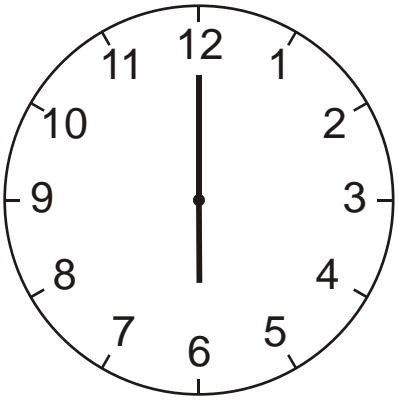

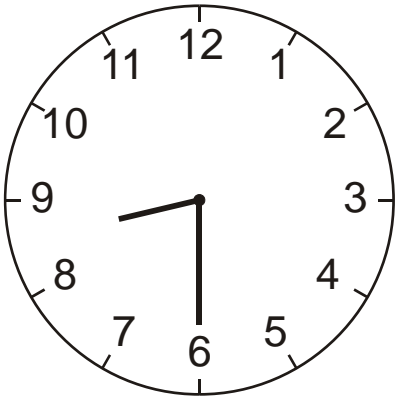

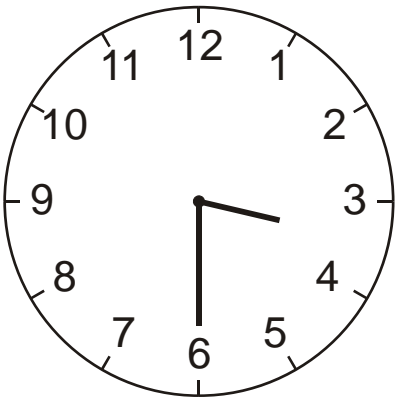

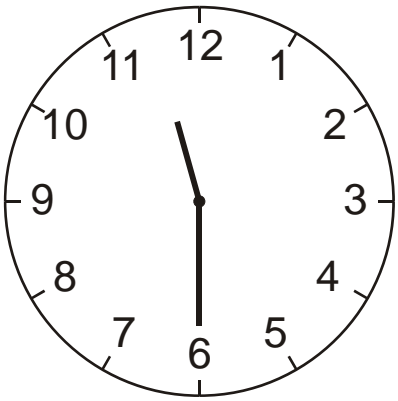

6. Draw a line **12** centimetres long.

Use a ruler.

7. Draw a tick (✓) on the clock which shows **half past three.**

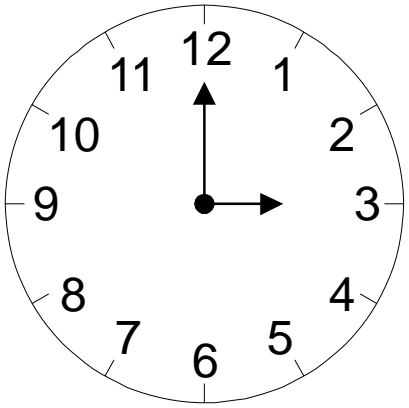

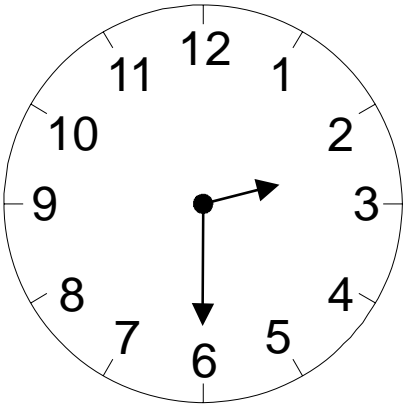

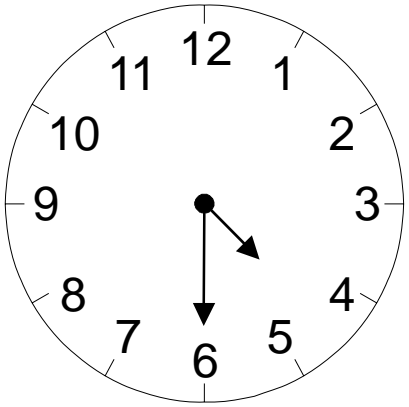

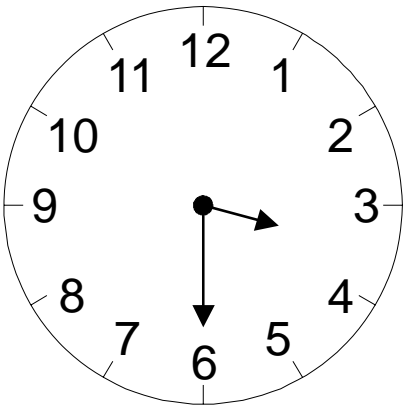

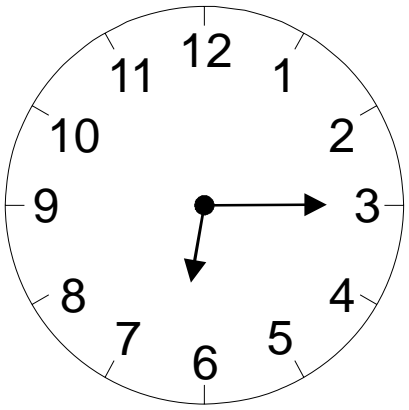

8.

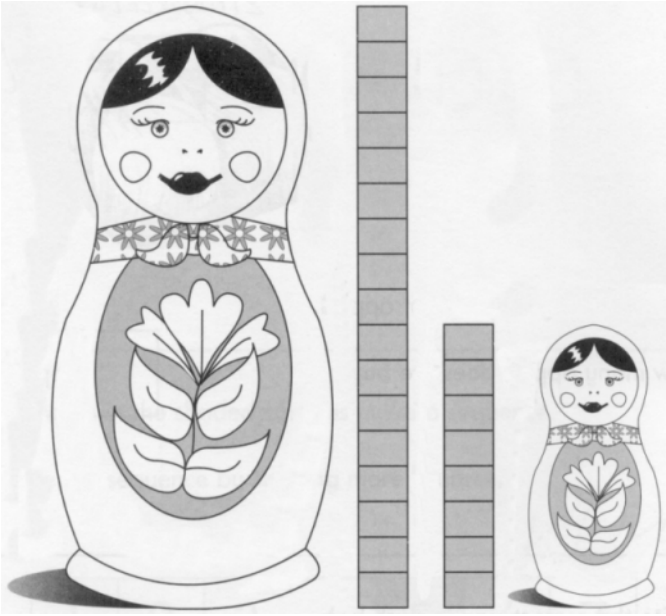

Ann measured the height of these 2 dolls in blocks.

How many blocks **taller** is the large doll?

blocks

9.

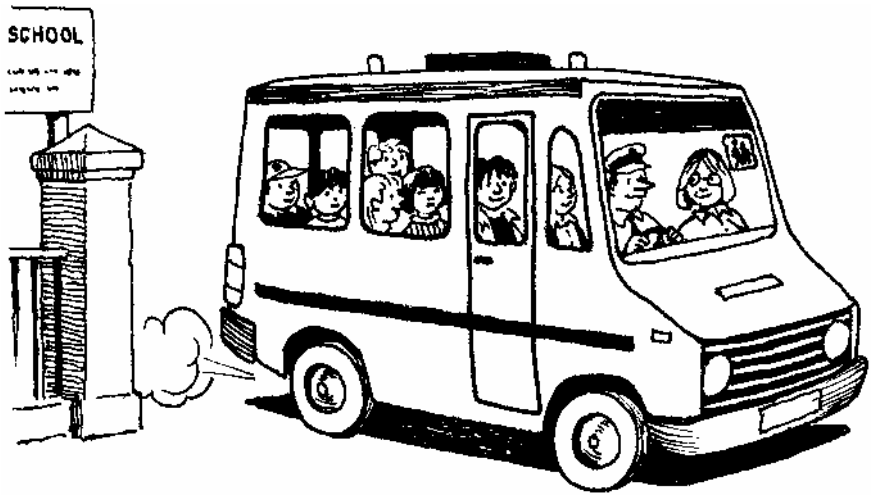

The bus left at **9 o'clock** to go to the zoo.

It arrived **1 hour and 15 minutes** later.

Draw a ring around the time it got to the zoo.

9:15 11:15 9:30

10:45 10:15

10.

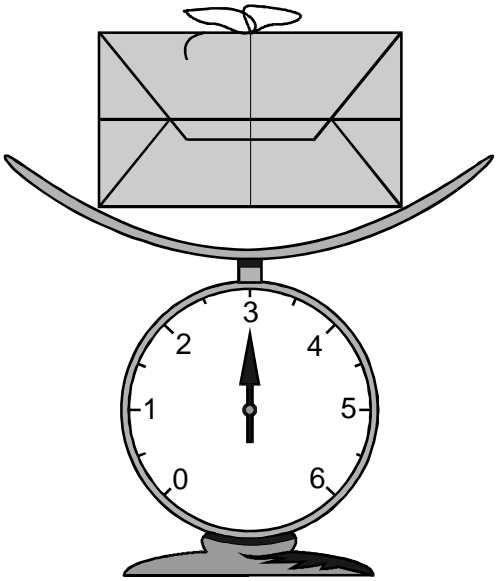

How much does this parcel weigh?

Match the correct label to the parcel.

- **3 centimetres**
- **3 kilograms**
- **3 metres**
- **3 litres**
- **3 kilometres**

11.

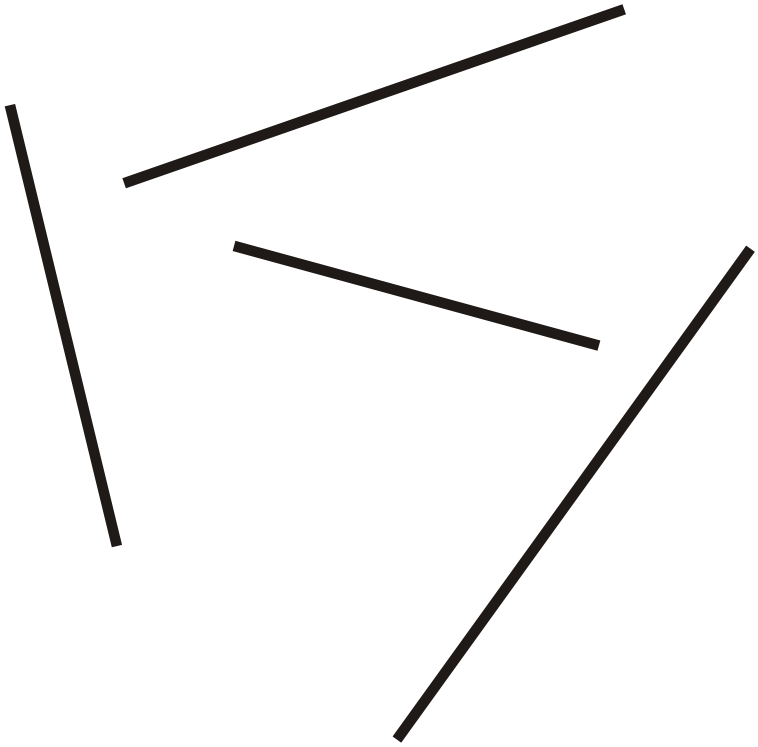

Find the longest line.

How long is it?

Use a ruler.

centimetres

LEVEL 2A

12.

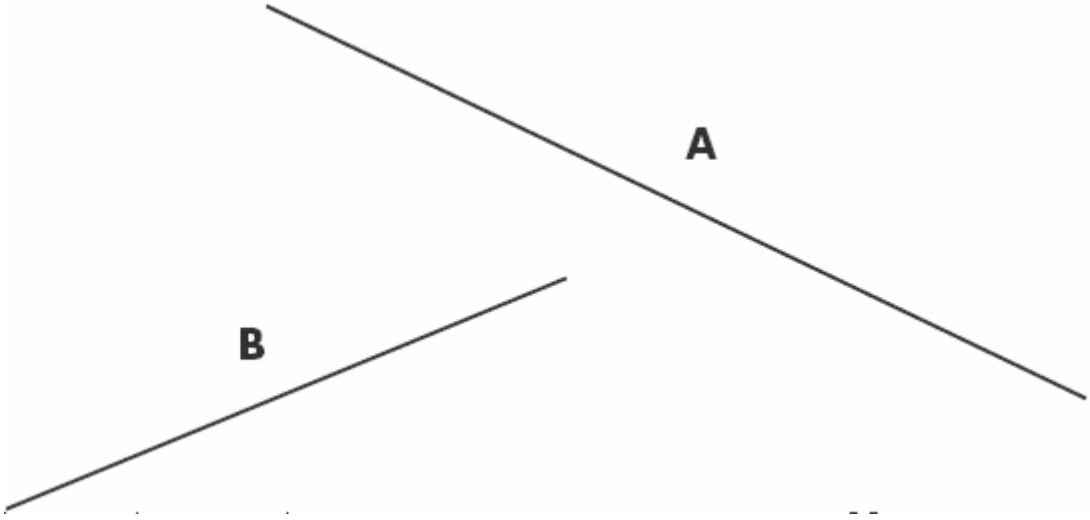

Measure these two lines.

How much **longer** is line **A** than line **B**?

cm

13.

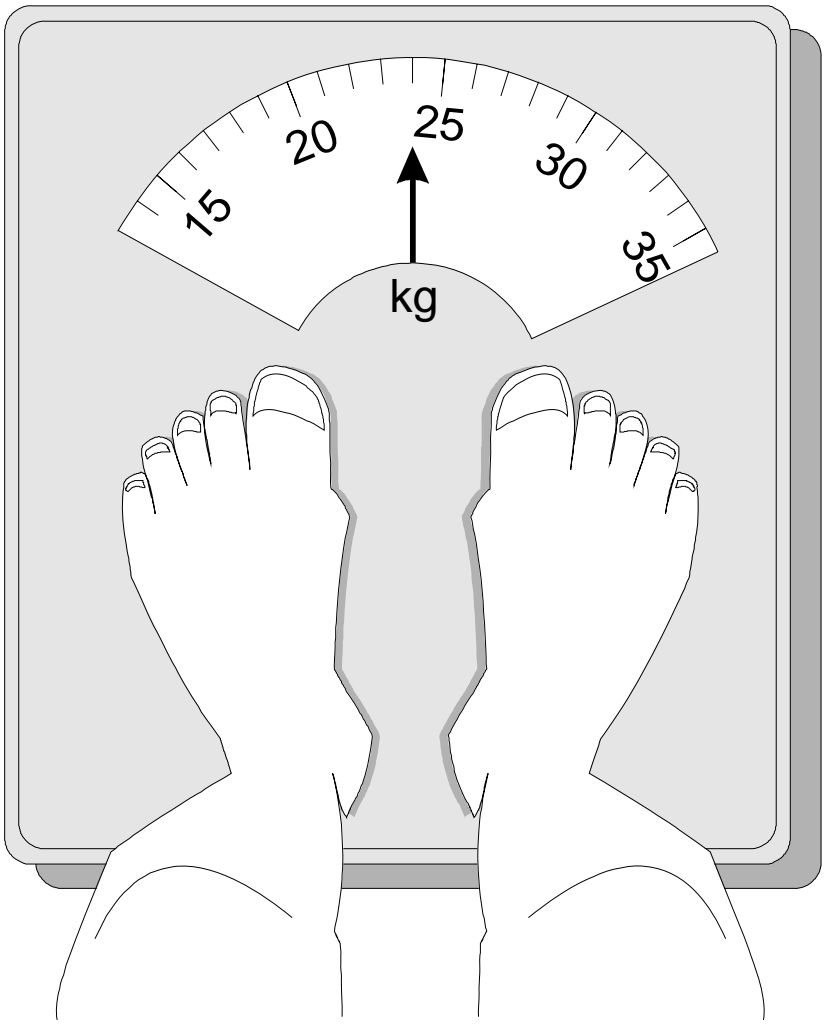

How heavy is Peter?

Peter is _____ kg

14.

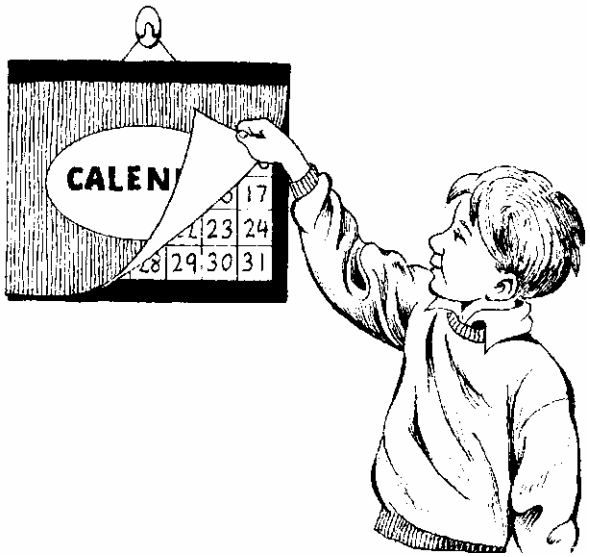

A week has **7** days.

How many weeks are there in **35** days?

weeks

15.

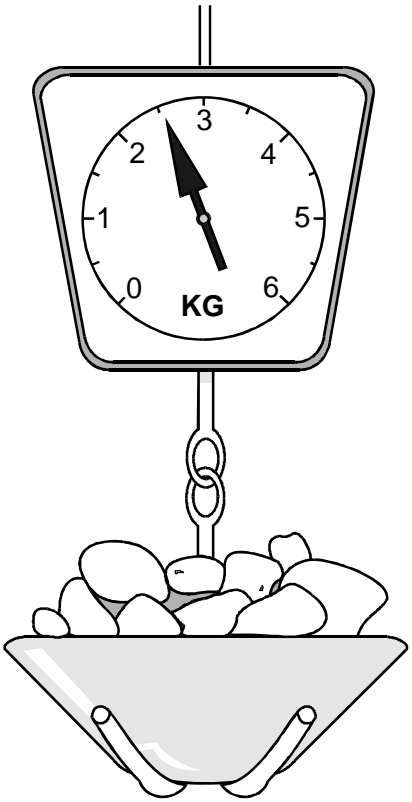

How much do the potatoes weigh?

kg

16. How long is a line **3cm longer** than this line?

Use a ruler.

cm

17. Choose a word from the box to finish each sentence

kilograms
litres
metres
hours

(a)

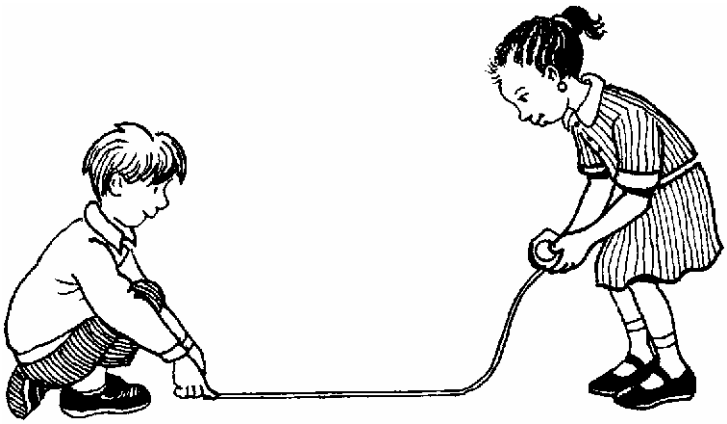

I can measure the length of the classroom.

in …….. .

(b)

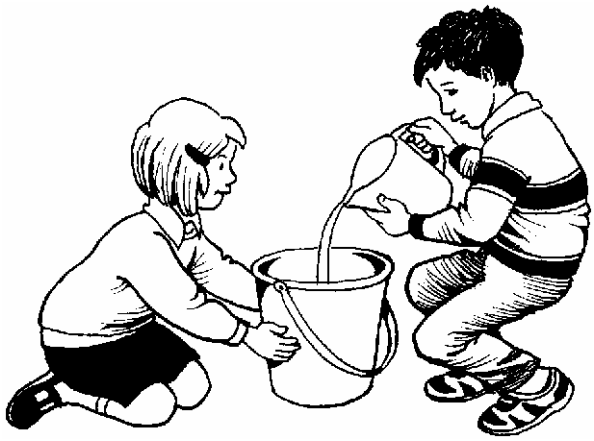

I can measure the capacity of a bucket

in ……...

18. Draw one line which is **twice as long** as this line.

Use a ruler.

19.

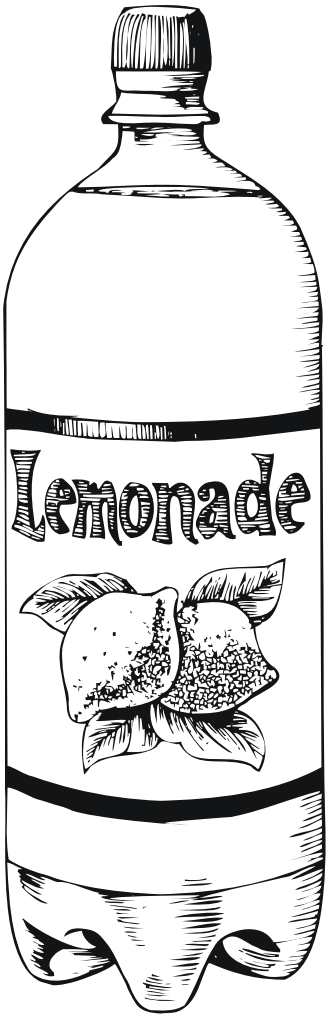

How much does the bottle hold?

Match the correct label to the bottle.

2 centimetres

2 kilograms

2 litres

2 metres

2 grams

LEVEL 3 (hardest)

20.

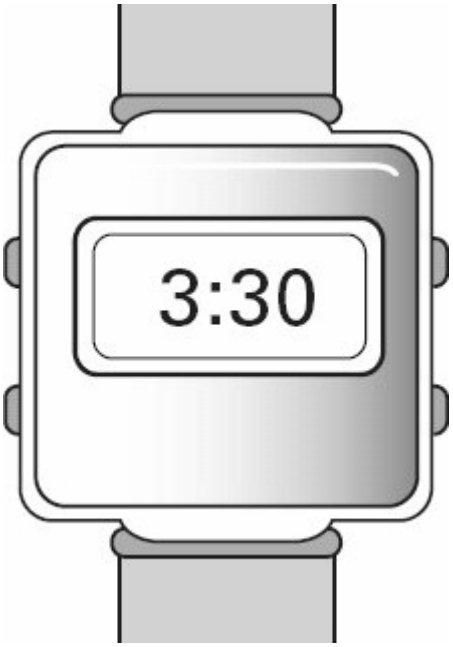

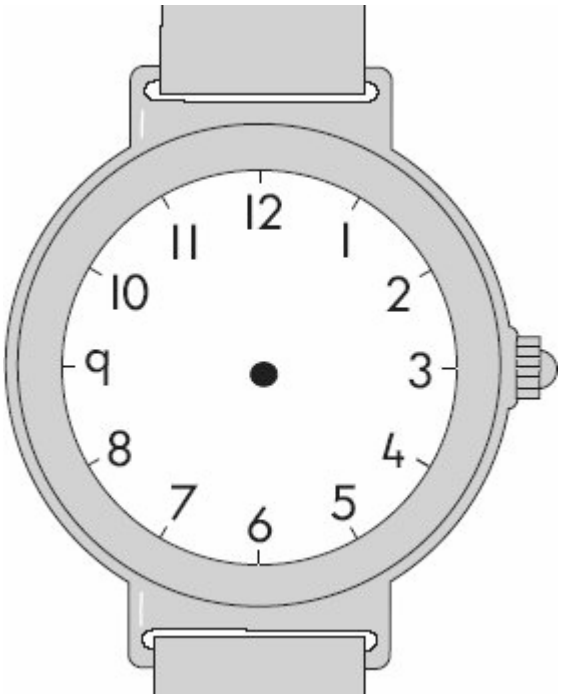

Sita's watch shows this time.

Harry's watch shows the same time.

Draw the hands on his watch.

21.

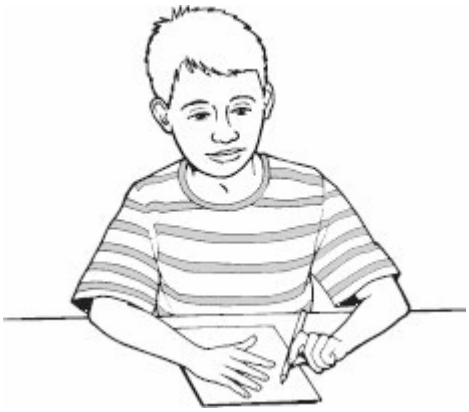

Harry does English and maths homework each week.

It takes him a total of two and a half hours.

He spends **80** minutes doing English homework.

How many **minutes** does he spend doing maths homework?

minutes

22. Harry leaves school at 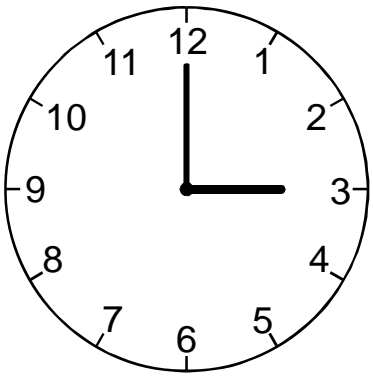

He gets home at 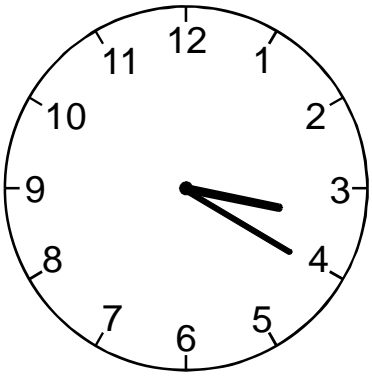

How long does he take to get home?

minutes

23.

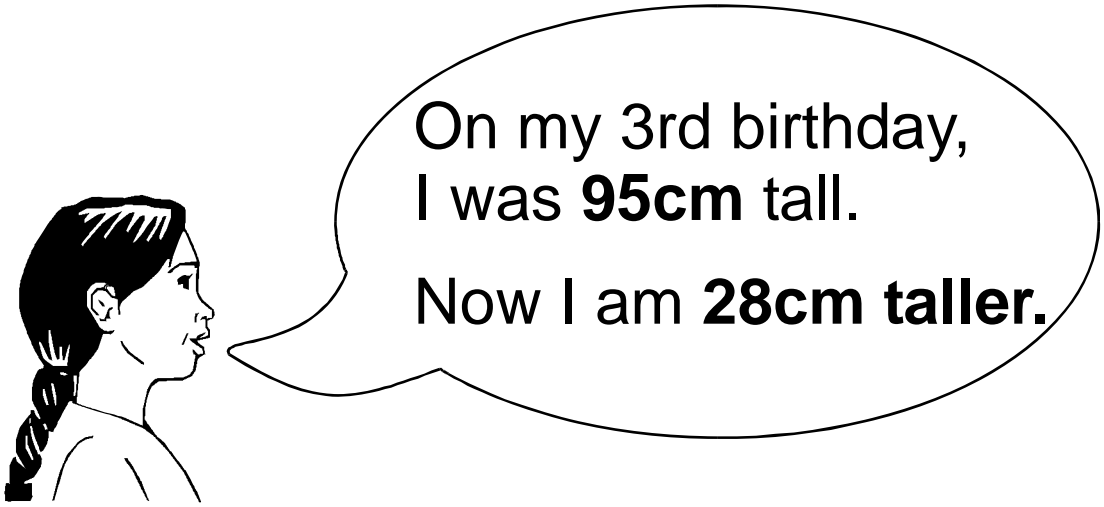

Sita

How tall is Sita now?

cm

24.

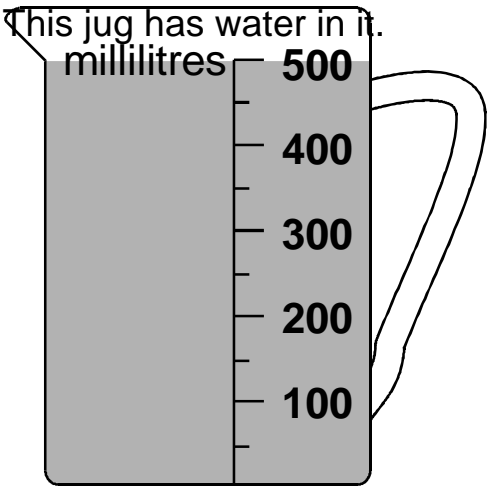

This jug has water in it.

Ravi pours **150 millilitres** of water out of this jug.

How much water will be left in the jug?

mililitres

25.

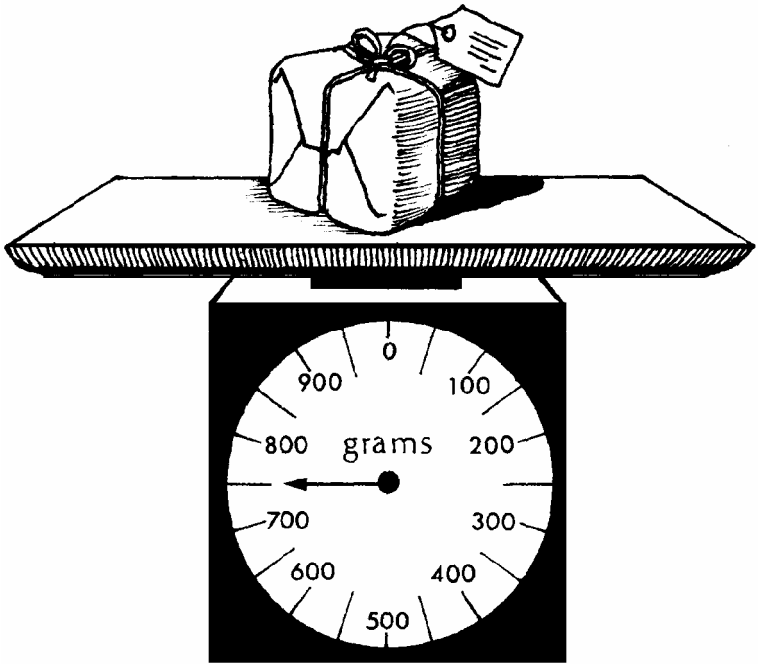

How heavy is the parcel?

grams